Ivy Global

SAT Online Subject Test

Mathematics Level 2

PDF downloads are for single print use only:

- To license this file for multiple prints, please email publishing@ivyglobal.com.
- Downloaded files may include a digital signature to track illegal distribution.
- Report suspected piracy to publishing@ivyglobal.com and earn a reward.

Learn more about our new SAT products at:
sat.ivyglobal.com

SAT Online Subject Test in Mathematics Level 2, Edition 1.2

This publication was written and edited by the team at IvyGlobal.

Editor-in-Chief: Nathan Létourneau
Producers: Lloyd Min and Junho Suh

Editors: Sacha Azor and Ian Greig

Contributors: Thea Bélanger-Polak, Ali Candib, Alex Dunne, Alex Emond, Mark Mendola, Ward Pettibone, Nathan Tebokkel, Yolanda Song

This product was developed by Ivy Global, a pioneering education company that delivers a wide range of educational services.

E-mail: publishing@ivyglobal.com
Website: http://www.ivyglobal.com

SAT is a registered trademark of the College Board, which is not affiliated with this publication.

YOUR NAME (PRINT): _____

LAST FIRST MI

Correct ● Incorrect	**Make sure you use a No. 2 pencil.** Each answer must be marked in the corresponding row on the answer sheet. Each bubble must be filled in completely and darkly within the lines. Extra marks on your answer sheet may be marked as incorrect answers and lower your score.

○ Literature	○ Mathematics Level 1	○ German
○ Biology E	● Mathematics Level 2	○ Italian
○ Biology M	○ U.S. History	○ Latin
○ Chemistry	○ World History	○ Modern Hebrew
○ Physics	○ French	○ Spanish

1 ⒶⒷⒸⒹⒺ	21 ⒶⒷⒸⒹⒺ	41 ⒶⒷⒸⒹⒺ	61 ⒶⒷⒸⒹⒺ	81 ⒶⒷⒸⒹⒺ
2 ⒶⒷⒸⒹⒺ	22 ⒶⒷⒸⒹⒺ	42 ⒶⒷⒸⒹⒺ	62 ⒶⒷⒸⒹⒺ	82 ⒶⒷⒸⒹⒺ
3 ⒶⒷⒸⒹⒺ	23 ⒶⒷⒸⒹⒺ	43 ⒶⒷⒸⒹⒺ	63 ⒶⒷⒸⒹⒺ	83 ⒶⒷⒸⒹⒺ
4 ⒶⒷⒸⒹⒺ	24 ⒶⒷⒸⒹⒺ	44 ⒶⒷⒸⒹⒺ	64 ⒶⒷⒸⒹⒺ	84 ⒶⒷⒸⒹⒺ
5 ⒶⒷⒸⒹⒺ	25 ⒶⒷⒸⒹⒺ	45 ⒶⒷⒸⒹⒺ	65 ⒶⒷⒸⒹⒺ	85 ⒶⒷⒸⒹⒺ
6 ⒶⒷⒸⒹⒺ	26 ⒶⒷⒸⒹⒺ	46 ⒶⒷⒸⒹⒺ	66 ⒶⒷⒸⒹⒺ	86 ⒶⒷⒸⒹⒺ
7 ⒶⒷⒸⒹⒺ	27 ⒶⒷⒸⒹⒺ	47 ⒶⒷⒸⒹⒺ	67 ⒶⒷⒸⒹⒺ	87 ⒶⒷⒸⒹⒺ
8 ⒶⒷⒸⒹⒺ	28 ⒶⒷⒸⒹⒺ	48 ⒶⒷⒸⒹⒺ	68 ⒶⒷⒸⒹⒺ	88 ⒶⒷⒸⒹⒺ
9 ⒶⒷⒸⒹⒺ	29 ⒶⒷⒸⒹⒺ	49 ⒶⒷⒸⒹⒺ	69 ⒶⒷⒸⒹⒺ	89 ⒶⒷⒸⒹⒺ
10 ⒶⒷⒸⒹⒺ	30 ⒶⒷⒸⒹⒺ	50 ⒶⒷⒸⒹⒺ	70 ⒶⒷⒸⒹⒺ	90 ⒶⒷⒸⒹⒺ
11 ⒶⒷⒸⒹⒺ	31 ⒶⒷⒸⒹⒺ	51 ⒶⒷⒸⒹⒺ	71 ⒶⒷⒸⒹⒺ	81 ⒶⒷⒸⒹⒺ
12 ⒶⒷⒸⒹⒺ	32 ⒶⒷⒸⒹⒺ	52 ⒶⒷⒸⒹⒺ	72 ⒶⒷⒸⒹⒺ	92 ⒶⒷⒸⒹⒺ
13 ⒶⒷⒸⒹⒺ	33 ⒶⒷⒸⒹⒺ	53 ⒶⒷⒸⒹⒺ	73 ⒶⒷⒸⒹⒺ	93 ⒶⒷⒸⒹⒺ
14 ⒶⒷⒸⒹⒺ	34 ⒶⒷⒸⒹⒺ	54 ⒶⒷⒸⒹⒺ	74 ⒶⒷⒸⒹⒺ	94 ⒶⒷⒸⒹⒺ
15 ⒶⒷⒸⒹⒺ	35 ⒶⒷⒸⒹⒺ	55 ⒶⒷⒸⒹⒺ	75 ⒶⒷⒸⒹⒺ	95 ⒶⒷⒸⒹⒺ
16 ⒶⒷⒸⒹⒺ	36 ⒶⒷⒸⒹⒺ	56 ⒶⒷⒸⒹⒺ	76 ⒶⒷⒸⒹⒺ	96 ⒶⒷⒸⒹⒺ
17 ⒶⒷⒸⒹⒺ	37 ⒶⒷⒸⒹⒺ	57 ⒶⒷⒸⒹⒺ	77 ⒶⒷⒸⒹⒺ	97 ⒶⒷⒸⒹⒺ
18 ⒶⒷⒸⒹⒺ	38 ⒶⒷⒸⒹⒺ	58 ⒶⒷⒸⒹⒺ	78 ⒶⒷⒸⒹⒺ	98 ⒶⒷⒸⒹⒺ
19 ⒶⒷⒸⒹⒺ	39 ⒶⒷⒸⒹⒺ	59 ⒶⒷⒸⒹⒺ	79 ⒶⒷⒸⒹⒺ	99 ⒶⒷⒸⒹⒺ
20 ⒶⒷⒸⒹⒺ	40 ⒶⒷⒸⒹⒺ	60 ⒶⒷⒸⒹⒺ	80 ⒶⒷⒸⒹⒺ	100 ⒶⒷⒸⒹⒺ

For automatic scoring and scaling, please visit **ivyglobal.com/study**.

Level 2 Mathematics Subject Test

Reference Materials

THE FORMULAS BELOW MAY BE USEFUL IN ANSWERING QUESTIONS ON THIS TEST.

$S = 4\pi r^2$ is the formula for the surface area of a sphere with a radius of r.

$V = \frac{1}{3}\pi r^2 h$ is the formula for a right circular cone with a radius of r and a height of h.

$V = \frac{4}{3}\pi r^3$ is the formula for a sphere with a radius of r.

$V = \frac{1}{3}Bh$ is the formula for a pyramid with a base area of B and a height of h.

When choosing an answer, find the CLOSEST answer possible. If the precise numerical value that you have found is not an answer choice, select the choice that is closest to your answer. Use the answer sheet and fill in the bubble corresponding to your choice.

Notes: (1) You ARE permitted the use of a graphing or scientific calculator, which you may use at your own discretion. You will also have to choose between degree or radian mode for some questions; , so keep track of what mode your calculator is in.

(2) You may assume that figures are drawn as accurately as possible UNLESS it is explicitly stated that a figure is not drawn to scale. Further, all figures are in a plane UNLESS it is stated otherwise.

(3) For any function f, unless otherwise specified, you may assume that a real number x is in the domain of f if and only if $f(x)$ is a real number. The range of f consists of all and only those real numbers of the form $f(x)$, where x is in the domain of f.

(4) Four formulas are provided in the box above for your reference.

GO ON TO THE NEXT PAGE

USE THIS SPACE FOR SCRATCHWORK.

1. If $3^{x-3} + 10 = 19$, then $x =$

   (A) 3
   (B) 4
   (C) 5
   (D) 6
   (E) 7

2. A number's prime factors are 2, 5, 7, 13, and 31. Which of the following must be a factor of the number?

   (A) 4
   (B) 6
   (C) 10
   (D) 15
   (E) 25

3. What is the slope of the line that passes through the points (5, 4) and (–2, 3)?

   (A) 0.14
   (B) 0.20
   (C) 0.33
   (D) 5.00
   (E) 7.00

4. What is the magnitude of the vector $\mathbf{v} = (5, 0, 7)$?

   (A) 0.0
   (B) 3.5
   (C) 4.2
   (D) 8.6
   (E) 12.0

GO ON TO THE NEXT PAGE

USE THIS SPACE FOR SCRATCHWORK.

5. $\frac{a^{-b}}{a^{a}} \times a^{2}$ is equivalent to

(A) a^{-a-b+2}

(B) a^{a-b+2}

(C) a^{a+b-2}

(D) $a^{-\frac{2b}{a}}$

(E) $-\frac{2b}{a}$

6. If f is a linear function with nonzero slope, and $c < d$, which of the following must be FALSE?

(A) $f(c) = f(d)$

(B) $f(c) \neq f(d)$

(C) $f(c) > f(d)$

(D) $f(c) < f(d)$

(E) $f(c) = 0$ or $f(d) = 0$

7. If $\sin\theta = \frac{4}{5}$, then $\cos\theta =$

(A) $\frac{4}{5}$

(B) $\frac{5}{4}$

(C) $\frac{\pi}{2} - \frac{4}{5}$

(D) $\frac{\pi}{2} - \theta$

(E) $\frac{3}{5}$

GO ON TO THE NEXT PAGE

USE THIS SPACE FOR SCRATCHWORK.

8. For which of the following values of x is $f(x) = \dfrac{7}{(x^4 - 5x^3 - 12x^2 + 36x)}$ defined?

(A) -3
(B) 0
(C) 2
(D) 3
(E) 6

If $a + b = 0$, then $|a| = |b|$.

9. If a and b are real numbers, which of the following can be inferred from the statement above?

(A) If $|a| = |b|$, then $a + b = 0$.
(B) If $|a| \neq |b|$, then $a + b \neq 0$.
(C) If $a + b \neq 0$, then $|a| \neq |b|$.
(D) If $a - b = 0$, then $|a| \neq |b|$.
(E) If $|a| \neq |b|$, then $a - b = 0$.

10. The mean of 7 numbers is 15. When an 8th number is added, the mean decreases to 12. What is the 8th number?

(A) -12
(B) -9
(C) 0
(D) 8
(E) 12

GO ON TO THE NEXT PAGE

USE THIS SPACE FOR SCRATCHWORK.

11. If $f(x) = 3x$, $g(x) = 5x + 3$, and $h(x) = 1 - x^2$, then $f(g(h(x)))=$

(A) $15x^2 + 15$

(B) $-15x^2 + 18$

(C) $-15x^2 + 24$

(D) $-225x^2 + 90x - 8$

(E) $-225x^2 - 90x - 8$

12. Which of the following is NOT a function of x?

(A)

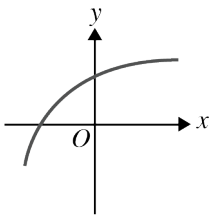

(B)

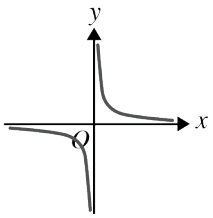

(C)

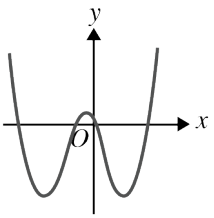

(D)

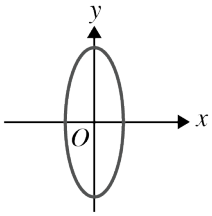

(E)

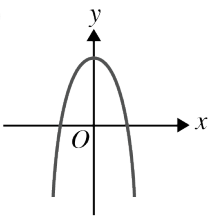

GO ON TO THE NEXT PAGE

USE THIS SPACE FOR SCRATCHWORK.

13. If a line is perpendicular to $y = \frac{1}{2}x - 3$, then its equation could be

(A) $y = -\frac{1}{2}x + 3$

(B) $y = 3x - \frac{1}{2}$

(C) $y = \frac{1}{\frac{1}{2}x - 3}$

(D) $y = 2x - 3$

(E) $y = -2x - 3$

14. If a pentagon P with vertices at $(-2, -4)$, $(-4, 1)$, $(-1, 4)$, $(2, 4)$, and $(3, 0)$ is reflected across the line $y = x$ to get a new pentagon, P', then one of the vertices of P' is

(A) $(0, -3)$
(B) $(4, 1)$
(C) $(2, 2)$
(D) $(4, -2)$
(E) $(-4, -2)$

15. Two poles stand on opposite sides of a level street that is 12 meters wide. If one pole is 5 meters taller than the other, what is the angle of elevation between the tops of the poles?

(A) $\sin^{-1}\left(\frac{5}{12}\right)$

(B) $\sin^{-1}\left(\frac{12}{13}\right)$

(C) $\tan^{-1}\left(\frac{5}{12}\right)$

(D) $\tan^{-1}\left(\frac{5}{13}\right)$

(E) $\cos^{-1}\left(\frac{5}{12}\right)$

GO ON TO THE NEXT PAGE

USE THIS SPACE FOR SCRATCHWORK.

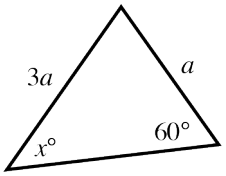

16. What is the value of $\sin(x°)$?

(A) 0.289
(B) 0.342
(C) 0.500
(D) 16.778
(E) Cannot be determined from the given information

17. Which of the following points is NOT a solution to both the inequalities $y > 9x - 8$ and $y < -x + 8$?

(A) $(-2, 15)$
(B) $(-1, 5)$
(C) $(0, 0)$
(D) $(1, 5)$
(E) $(1, 2)$

GO ON TO THE NEXT PAGE

USE THIS SPACE FOR SCRATCHWORK.

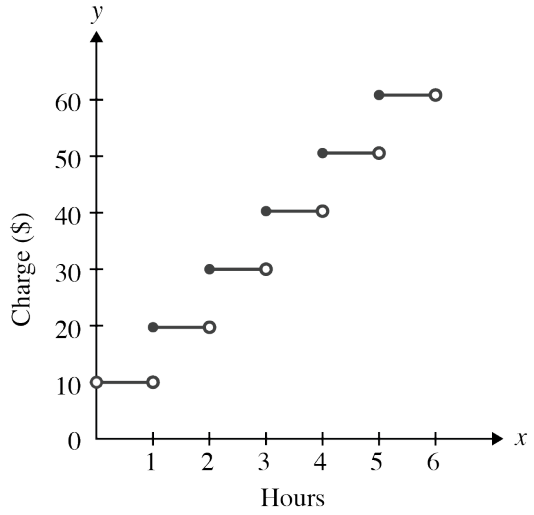

18. A lawn mowing company charges its customers according to the step function $y = 10\lfloor x + 1 \rfloor$, for all $x > 0$, as shown in the graph above. If a customer's lawn takes 2 hours and 17 minutes to mow, how much does the company charge?

(A) \$32.83

(B) \$30.00

(C) \$22.83

(D) \$22.00

(E) \$20.00

19. What is the range of the function $y = 5 + 3\sin(\pi - x)$?

(A) $-3 \le y \le 3$

(B) $-2 \le y \le 8$

(C) $0 \le y \le 6$

(D) $2 \le y \le 8$

(E) $y \in \mathbb{R}$

GO ON TO THE NEXT PAGE

USE THIS SPACE FOR SCRATCHWORK.

20. If $g(x) = f(-x)$ for all real numbers x, and if (3, 2) is a point on the graph of g, which of the following points MUST be on the graph of f?

(A) (3, 2)
(B) (3, –2)
(C) (–3, 2)
(D) (–3, –2)
(E) (2, 3)

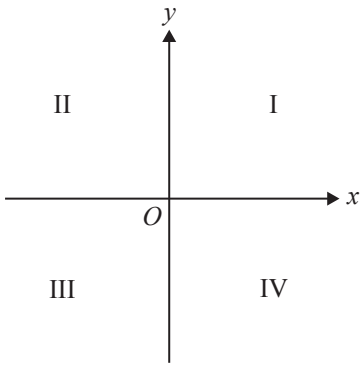

21. The figure above shows xy-coordinate space divided into four quadrants. If an angle measuring $a°$ is located in Quadrant II, then which of the following statements must be true?

I. cos (90° – a°) is positive
II. tan (a°) is positive
III. a is positive

(A) I only
(B) II only
(C) I and III
(D) II and III
(E) I, II, and III

GO ON TO THE NEXT PAGE

USE THIS SPACE FOR SCRATCHWORK.

22. If $f(x) = x^3 + 2x^2 - 9x - 18$, which of the following statements is true?

(A) $f(x) = 0$ has three real solutions.

(B) $f(x) \geq -18$ for all $x \geq 0$.

(C) $f(x) \leq -18$ for all $x \leq 0$.

(D) The function $f(x)$ is decreasing for $x \leq -3$.

(E) The function $f(x)$ is increasing for $x \geq -3$.

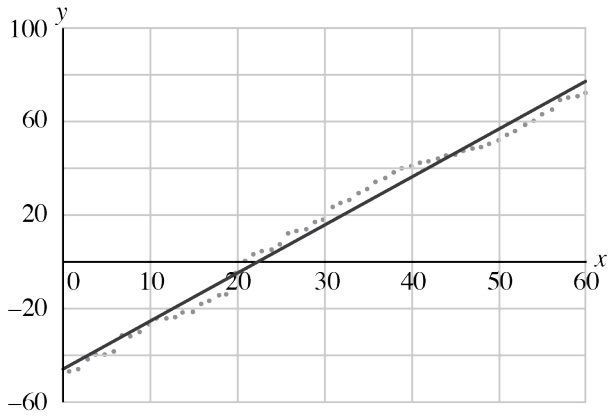

23. If a least-squares linear regression is used to model data, as shown in the graph above, what is a reasonable y–value estimate for an x–value of 197?

(A) 202

(B) 245

(C) 352

(D) 459

(E) 512

GO ON TO THE NEXT PAGE

USE THIS SPACE FOR SCRATCHWORK.

24. If $f:(x, y) \to (x + y, 2y - x)$ for every coordinate pair in the xy-plane, for what points (x, y) is it true that $f:(x, y) \to (x, y)$?

(A) The set of points (x, y) such that $x = 0$

(B) The set of points (x, y) such that $y = 0$

(C) The set of points (x, y) such that $x = y$

(D) The set of points (x, y) such that $x = 2y$

(E) $(0, 0)$ only

25. In Canada in 2014, the average wholesale price of soybeans was \$0.24 per pound. In 2015, the average wholesale price of soybeans was \$0.16 per pound. If a retailer purchased 20,000 pounds of soybeans in 2014 and in 2015, what was the percent change in the retailer's expenses from 2014 to 2015?

(A) –8%

(B) –33%

(C) –50%

(D) 8%

(E) 33%

26. If $f^{-1}(x) = \sqrt{7x^3}$ for $x \geq 0$, then $f(6) =$

(A) 0.6297

(B) 0.9499

(C) 1.7261

(D) 38.8844

(E) 136.0233

GO ON TO THE NEXT PAGE

USE THIS SPACE FOR SCRATCHWORK.

27. The cross-sectional area of a uranium nucleus is 1 *barn*, or 10^{-28} square meters. The amount of area required to sustain a cow for a year is 1 *cow's grass*, or 2.48×10^{4} square meters. How many barns are in 1 cow's grass?

(A) 4.03×10^{-33}

(B) 4.03×10^{-28}

(C) 2.48×10^{-28}

(D) 2.48×10^{28}

(E) 2.48×10^{32}

$$A = \{-10, -5, -3, -1, 0, 1, 3, 5, 10\}$$

28. The elements of Set A, shown above, are multiplied by 2 to get Set B. Which of the following is true about Set B?

(A) The mean of B is greater than the mean of A.

(B) The median of B is greater than the median of A.

(C) The median of B is less than the median of A.

(D) The standard deviation of B is equal to the standard deviation of A.

(E) The standard deviation of B is exactly twice the standard deviation of A.

29. If $f(2x) = x + 5$ and $f(g(6)) = 13$, then $2g(6) =$

(A) 6

(B) 16

(C) 32

(D) 36

(E) 64

GO ON TO THE NEXT PAGE

USE THIS SPACE FOR SCRATCHWORK.

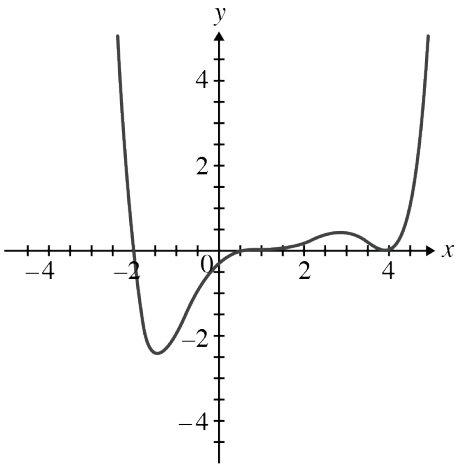

30. Which of the following functions could produce the graph above?

(A) $f(x) = 0.01(x - 1)(x - 4)(x + 2)$

(B) $f(x) = 0.01(x + 1)^3(x + 4)^2(x - 2)$

(C) $f(x) = 0.01(x + 1)^2(x + 4)^3(x - 2)^2$

(D) $f(x) = 0.01(x - 1)^3(x - 4)^2(x + 2)$

(E) $f(x) = 0.01(x - 1)^2(x - 4)^3(x + 2)^2$

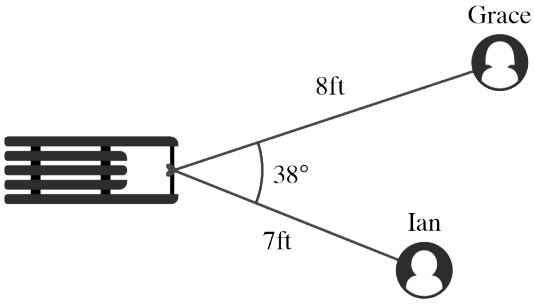

31. Grace and Ian are working together to pull a sled, as shown in the figure above. If the angle between their ropes is 38°, what is the distance between them, to the nearest foot?

(A) 4

(B) 5

(C) 6

(D) 7

(E) 8

GO ON TO THE NEXT PAGE

USE THIS SPACE FOR SCRATCHWORK.

32. If $f(x) = 2x^3 + kx^2 - 2x - 3$ and $x - 1$ is a factor of $f(x)$, then $k =$

(A) -1
(B) 0
(C) 2
(D) 3
(E) 5

33. How many different possible committees of 5 people can be chosen from a group of 15 people?

(A) 75
(B) 120
(C) 225
(D) 3,003
(E) 3,628,800

34. If matrix A has dimensions 2×7 and matrix B has dimensions 7×5, what are the dimensions of the product matrix AB?

(A) 2×2
(B) 2×5
(C) 5×2
(D) 7×7
(E) The product AB does not exist.

GO ON TO THE NEXT PAGE

USE THIS SPACE FOR SCRATCHWORK.

35. For which of the following functions is the range equal to all real numbers?

(A) $f(x) = \frac{1}{2}x\left(x^3 - \frac{1}{5}x\right)$

(B) $f(x) = x(3x^5 + 2x)$

(C) $f(x) = 112x^{14} - 23x^8 - 14x$

(D) $f(x) = \frac{2}{3}x^3(10x^3)(12x^3)$

(E) $f(x) = (3x^2 - x)\left(\frac{5}{13}x^2\right)$

36. $\dfrac{\log_3 1{,}000{,}000}{\log_3 1{,}000} =$

(A) 1,000

(B) 100

(C) 20

(D) 10

(E) 2

37. A positive integer n is called "powerful" if, for every prime factor p of n, p^2 is also a factor of n. An example of a powerful number is

(A) 240

(B) 297

(C) 300

(D) 336

(E) 392

GO ON TO THE NEXT PAGE

USE THIS SPACE FOR SCRATCHWORK.

38. The first three terms of a geometric sequence are $a_1 = 1$, $a_2 = -3$, and $a_3 = 9$. What is the formula for the nth term in the sequence?

(A) $a_n = 3^n$
(B) $a_n = 3^{n-1}$
(C) $a_n = (-3)^n$
(D) $a_n = (-3)^{n-1}$
(E) $a_n = (-3)^{2n-1}$

39. $(i + 1)(5 - 5i)(5 + 5i) =$

(A) $50 + 50i$
(B) $50 - 50i$
(C) $25 + 25i$
(D) $25 - 25i$
(E) 0

40. If the distance between point $R\ (a, a, a)$ and point $J\ (6, -2, 0)$ is 10, then the value of a could be

(A) $\frac{10}{3}$
(B) 4
(C) 5
(D) 6
(E) 10

GO ON TO THE NEXT PAGE

USE THIS SPACE FOR SCRATCHWORK.

41. Under which of the following conditions must $\frac{a+b}{a-b}$ be negative?

(A) $b = -a$

(B) $b < 0 < a$

(C) $a < 0 < b$

(D) $|b| < |a|$

(E) $|a| < |b|$

42. A circle passes through the points (3, 4) and (5, 7). Which of the following points CANNOT lie on the circle?

(A) (–2, –1)

(B) (3, 2)

(C) (5, 5)

(D) (6, 4)

(E) (–1, –2)

43. If $\cos(2x) = \frac{1}{2}$, what is a possible value for x?

(A) 420°

(B) 60°

(C) –45°

(D) –150°

(E) –720°

GO ON TO THE NEXT PAGE

USE THIS SPACE FOR SCRATCHWORK.

44. What expression can replace a in the equation $(\sqrt[x]{64})(\sqrt[y]{64}) = \sqrt[a]{64}$?

(A) $x + y$

(B) $x - y$

(C) $\dfrac{1}{x+y}$

(D) $\dfrac{1}{\frac{1}{x}+\frac{1}{y}}$

(E) $\dfrac{1}{x}+\dfrac{1}{y}$

45. At what value of x does the function $f(x) = x + 5 - \dfrac{x-3}{x^2-1}$ intersect its oblique asymptote?

(A) –3

(B) 1

(C) 3

(D) 5

(E) $f(x)$ does not intersect any of its asymptotes.

46. The shape of the graph represented by the equations $\begin{cases} x = \cos t \\ y = \sin t \end{cases}$, for $0 \le t \le \pi$, is

(A) a circle

(B) a semicircle

(C) a sigmoid

(D) a parabola

(E) a line

GO ON TO THE NEXT PAGE

USE THIS SPACE FOR SCRATCHWORK.

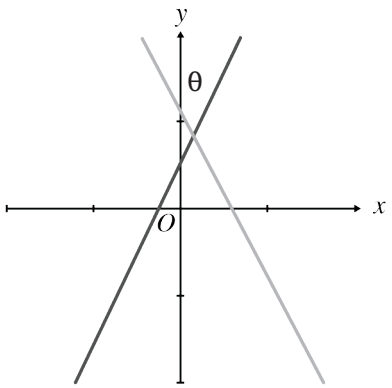

47. The graph above shows the lines $y = 2x + 7$ and $y = -2x + 12$. What is the measure of angle θ, in degrees?

(A) 30.00
(B) 36.87
(C) 45.00
(D) 53.13
(E) 126.9

48. A meteorologist reports that there is a 30% probability of rain and no sun. If there is a 40% probability of no rain, then the probability of both rain and sun is

(A) 0.16
(B) 0.24
(C) 0.30
(D) 0.50
(E) 0.60

GO ON TO THE NEXT PAGE

USE THIS SPACE FOR SCRATCHWORK.

49. Alex grows an initial culture of 100 *Rhizopus stolonifer* fungi on a sample of bread. She wants to model the growth of the fungi according to the exponential equation $A = Pe^{rt}$, where A is the final number of fungi, P is the initial number, r is the growth rate, and t is time elapsed in hours. If after 5 hours she measures the number of fungi to be 750, what is the value of r?

(A) 0.403

(B) 0.863

(C) 2.015

(D) 4.317

(E) 7.500

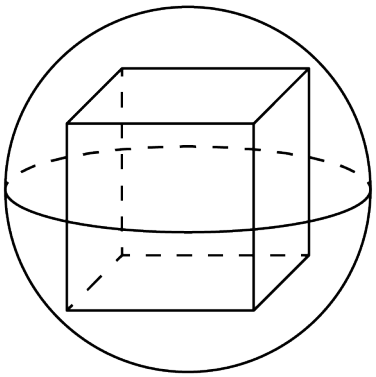

50. What is the surface area of a cube inscribed in a sphere with a radius of 8, as shown above?

(A) 85.3

(B) 512.0

(C) 768.0

(D) 788.3

(E) 804.3

STOP

If you complete this test before the end of your allotted time, you may check your work.

Answers and Scoring

Answers and Scoring

Answers

1. C	11. C	21. A	31. B	41. E
2. C	12. D	22. A	32. D	42. E
3. A	13. E	23. C	33. D	43. D
4. D	14. E	24. E	34. B	44. D
5. A	15. C	25. B	35. D	45. C
6. A	16. A	26. C	36. E	46. B
7. E	17. A	27. E	37. E	47. D
8. D	18. B	28. E	38. D	48. C
9. B	19. D	29. C	39. A	49. A
10. B	20. C	30. D	40. D	50. B

Raw Scores

To score your test, first use the answer key to mark each of your responses as correct or incorrect. Don't mark or count questions you left blank. Then, calculate your **raw score** for each section by subtracting one fourth the number of incorrect responses from the number of correct responses. Scores should be rounded to the nearest whole number, with .5 and above rounding up. Use the tables below to help you calculate your scores:

Raw Score		
Number Correct		_____ –
Number Incorrect	_____ / 4 =	_____
Raw Score		= _____

Scaled Scores

Once you have found your raw score for the test, convert it into an approximate **scaled test score** using the following chart. To find your scaled test score, find the row in the Raw Score column which corresponds to your raw score, then check the column next to it for the scaled score. For example, if you had a raw score of 31, your scaled score would be 680. Keep in mind that these scaled scores are estimates only. Your actual SAT Subject Test in Mathematics Level 2 score will be scaled against the scores of all other students at your grade level taking the test on your test date.

Scaled Score							
Raw Score	Scaled Score	Raw Score	Scaled Score	Raw Score	Scaled Score	Raw Score	Scaled Score
50	800	**34**	710	**18**	560	**2**	440
49	800	**33**	700	**17**	560	**1**	430
48	800	**32**	690	**16**	550	**0**	410
47	800	**31**	680	**15**	540	**-1**	390
46	800	**30**	670	**14**	530	**-2**	370
45	800	**29**	660	**13**	530	**-3**	360
44	800	**28**	650	**12**	520	**-4**	340
43	800	**27**	640	**11**	510	**-5**	340
42	790	**26**	630	**10**	500	**-6**	330
41	780	**25**	630	**9**	500	**-7**	320
40	770	**24**	620	**8**	490	**-8**	320
39	760	**23**	610	**7**	480	**-9**	320
38	750	**22**	600	**6**	480	**-10**	320
37	740	**21**	590	**5**	470	**-11**	310
36	730	**20**	580	**4**	460	**-12**	310
35	720	**19**	570	**3**	450		

Use the space below to record your scaled score:

Scaled Score: _____